RECALL:
Isomers are compounds with the same molecular formula & a different arrangement of atoms in the molecule

- Structural (Constitutional) Isomers
- Stereoisomers
  - Diastereomers
  - Enantiomers

A molecular conformation is any spatial arrangement of atoms that can be interconverted by rotation about single bonds of the molecule

Conformation of Butane:

- Most stable (most populated conformation) is called anti and has groups as far away as possible
- Dihedral angle refers to angle between the two methyl groups

A

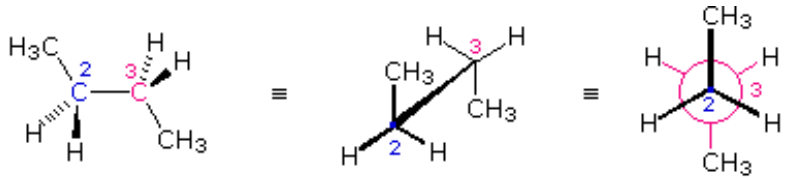

Anti Conformation

Most stable, staggered

Dihedral angle = 180°

B

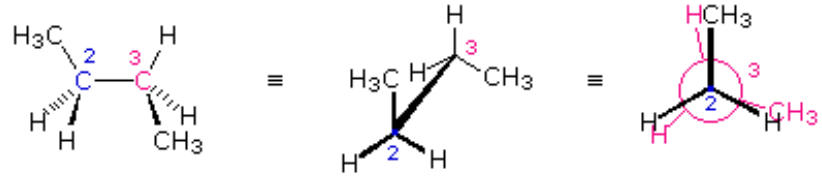

Eclipsed Conformation

Dihedral angle = 120°

Repulsion = steric effect

Not as stable as anti

C

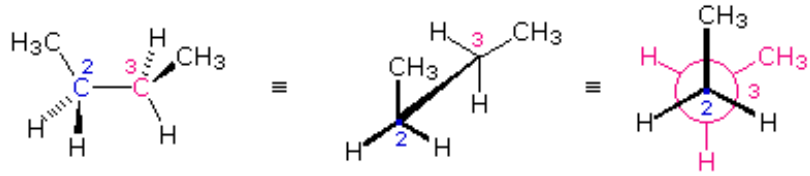

Gauche Conformation

Dihedral angle = 60°

Least stable (syn) eclipsed

D

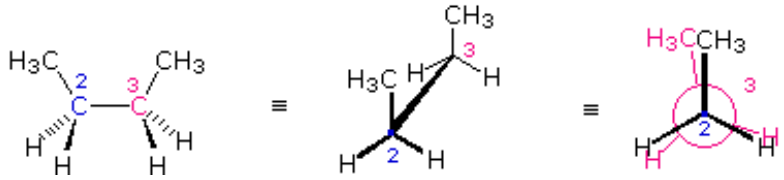

Eclipsed Conformation

Dihedral angle = 0°

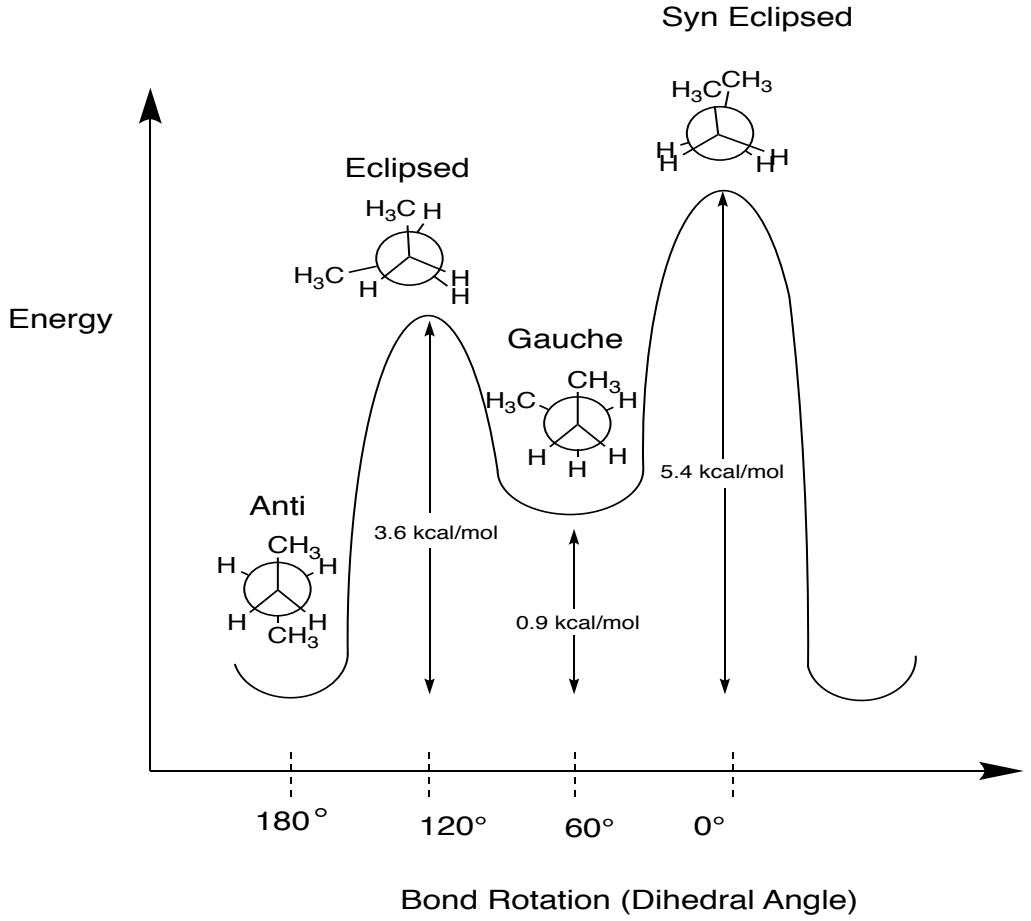

Butane Conformational Energy Diagram:

Cycloalkane Conformations:

Cyclopropane –bond angle 60° – relatively rigid structure, very reactive

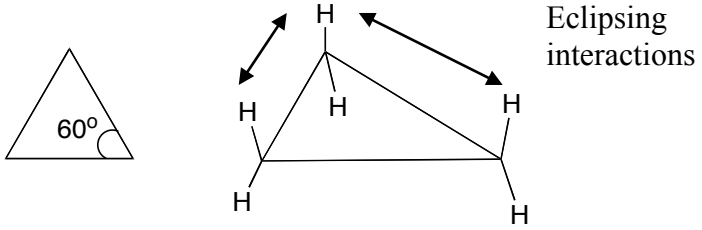

Cyclobutane – bond angle close to 90° – does have some flexibility

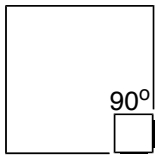

3D structure of cyclobutane:

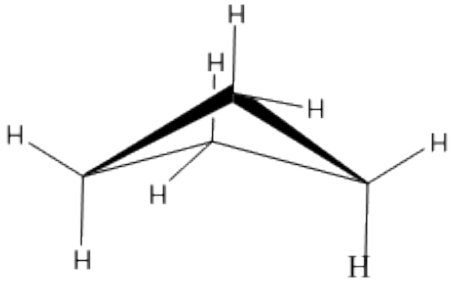

Cyclopentane – bond angles nominally 108° – more flexible than cyclobutane

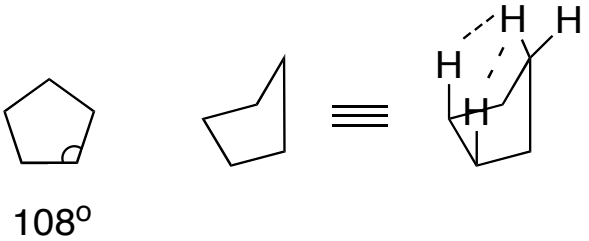

Cyclohexane – bond angles actually 109°, not 120° as in flat hexagon

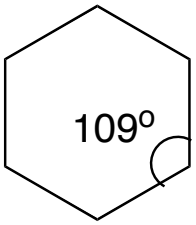

Cyclohexane Conformations – How to draw:

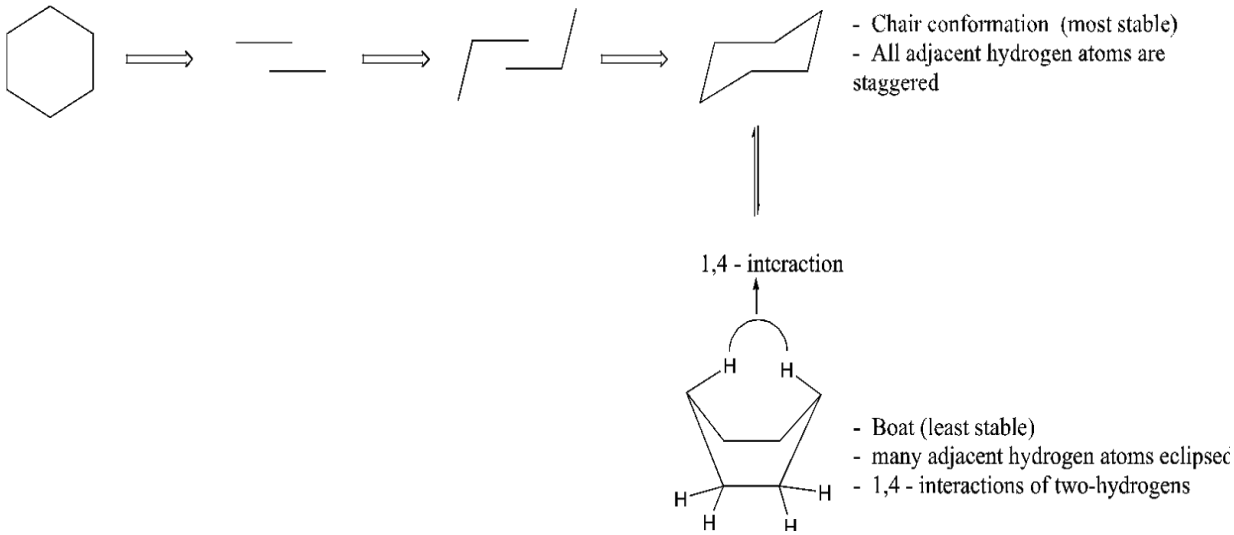

Another way to draw cyclohexane:

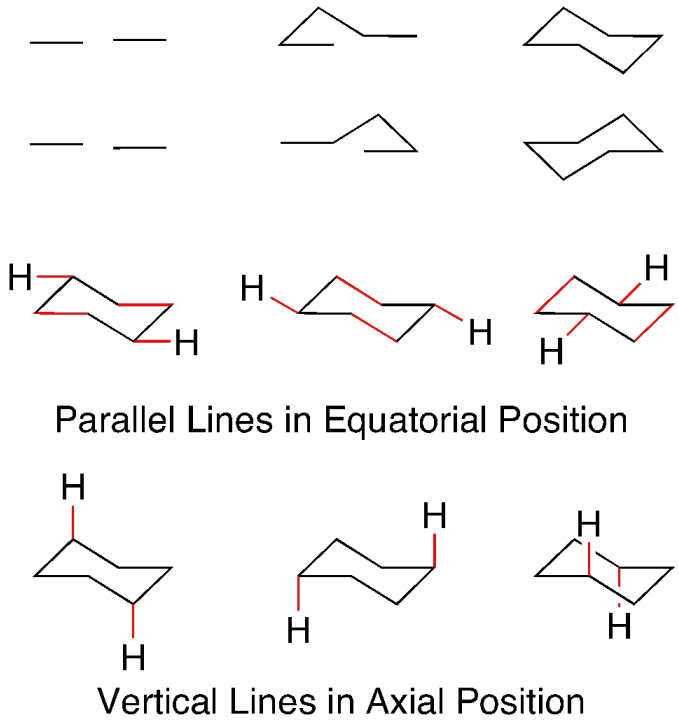

Cyclohexane Conformations Axial vs Equatorial Positions

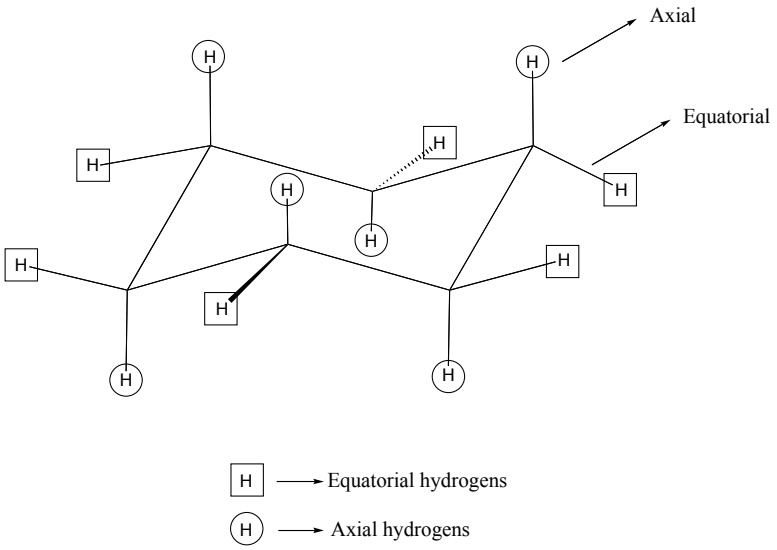

<u>Substituted Cyclohexanes</u> – Draw the most stable conformation

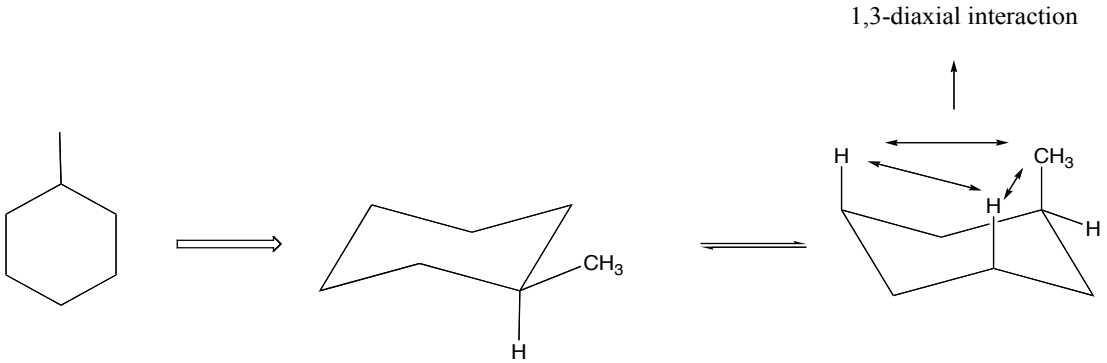

- Largest (bulkiest group close to ring) group placed equatorial – otherwise get unfavorable 1,3-diaxial interactions

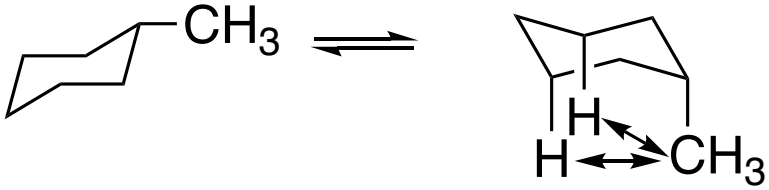

- 1,3-diaxial interaction (steric effect) makes this conformation less stable.

Equatorial methyl interaction
More stable

Axial methyl interaction
Less stable

<u>Examples of Most Stable Conformation of Substituted Cyclohexanes</u> :

1.

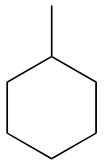

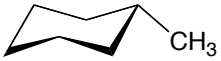

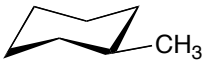

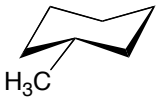

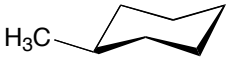

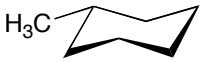

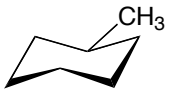

Methylcyclohexane
   – 6 drawings of same molecule

2.

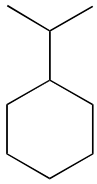

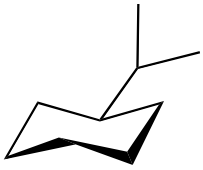

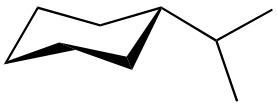

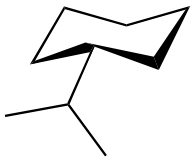

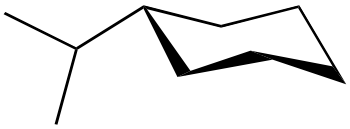

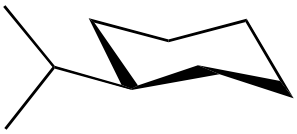

Isopropylcyclohexane

NB: For most stable conformation, largest group at equatorial position

<u>Examples of Most Stable Conformation of Polysubstituted cyclohexanes:</u>

Examples:

1)

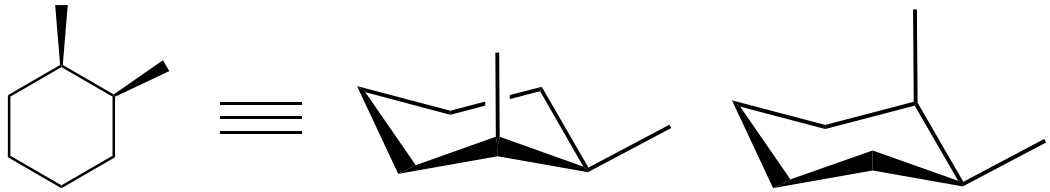

cis-1,2-dimethylcyclohexane

- One methyl group axial and one methyl group equatorial

2)

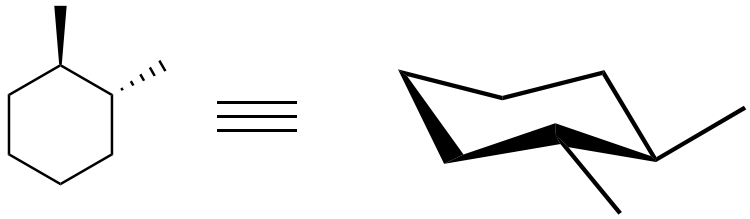

trans-1,2-dimethylcyclohexane (a stereoisomer (diastereomer) of above structures)

- Both methyl groups equatorial

3)

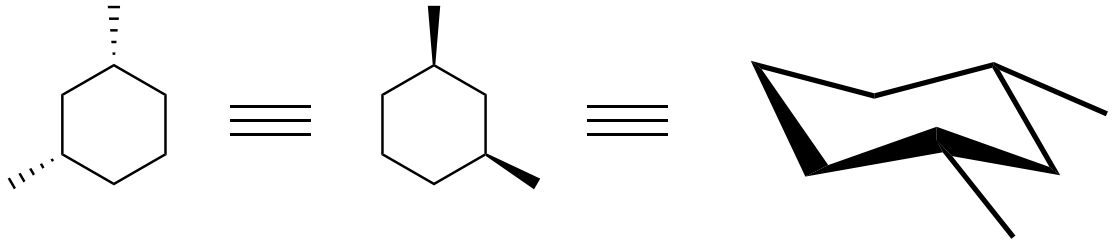

cis-1,3-dimethylcyclohexane (a structural isomer of above structures)

- Both methyl groups equatorial

4)

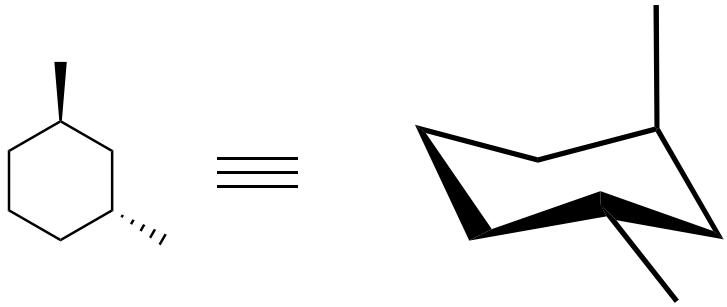

trans-1,3-dimethylcyclohexane : a stereoisomer of above cis-1,3- dimethylcyclohexane

- One methyl group axial and one methyl group equatorial

5)

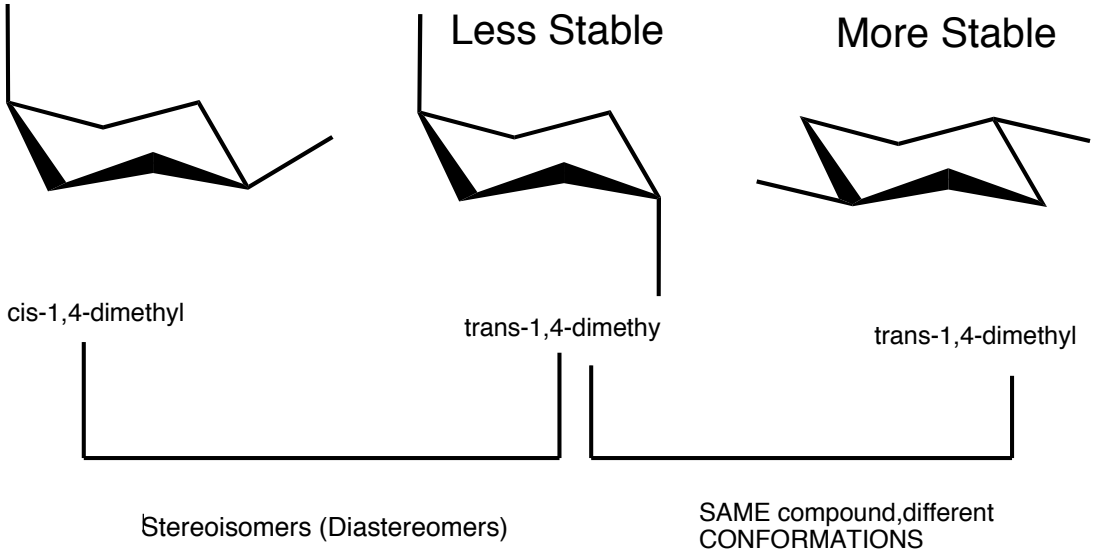

cis-1,4-dimethylcyclohexane and trans-1,4-dimethylcyclohexane:

6) cis-1,4-dimethylcyclohexane:

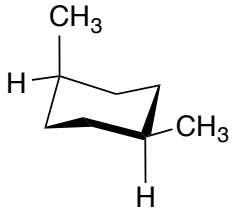

cis-1,4-dimethylcyclohexane

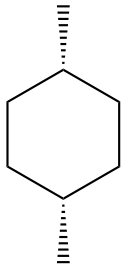

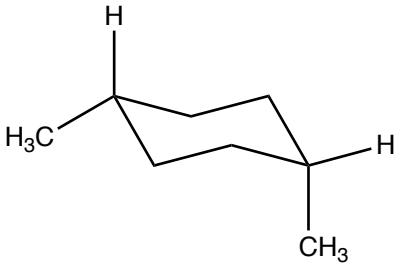

7) trans-1,4-dimethylcyclohexane:

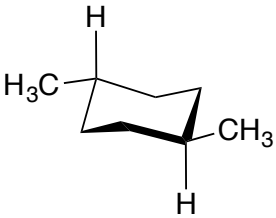

trans-1,4-dimethylcyclohexane

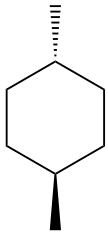

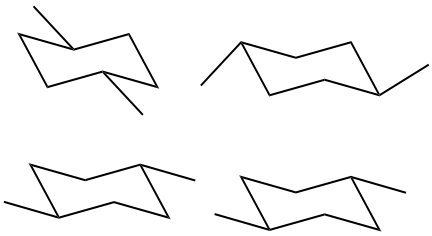

<u>How to draw the most stable conformation of substituted cyclohexanes:</u>

1. Start by drawing the chair conformation of cyclohexane
   Put the largest group in an equatorial position

2.

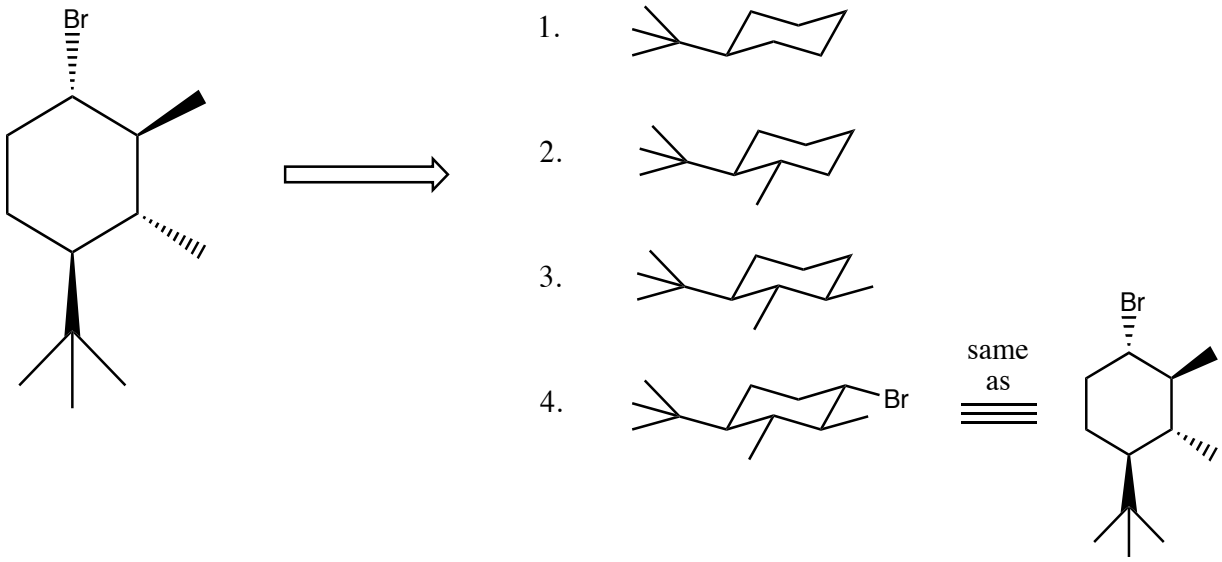

Draw the next group(s) on the correct atom(s) with respect to the largest group in correct geometry

Note that the largest substituent (tertiary butyl) is placed in the equatorial position to avoid destabilizing 1,3-diaxial interactions

<u>Another example:</u>

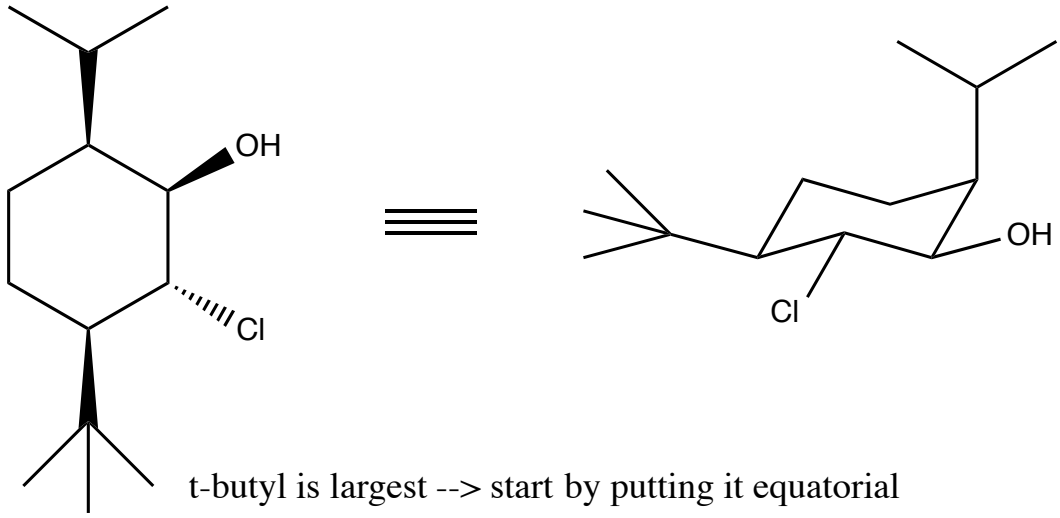

t-butyl is largest --> start by putting it equatorial

Examples of Basic Bicyclic Compounds:

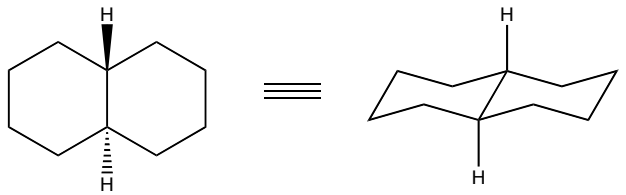

trans-Decalin: ($C_{10}H_{18}$)

Stereoisomers

2 degrees of unsaturation

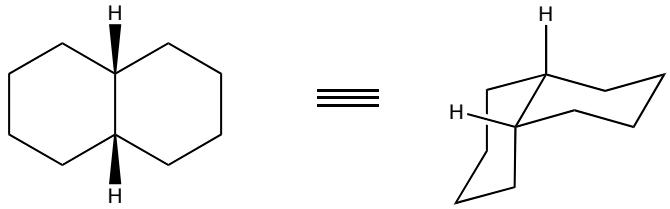

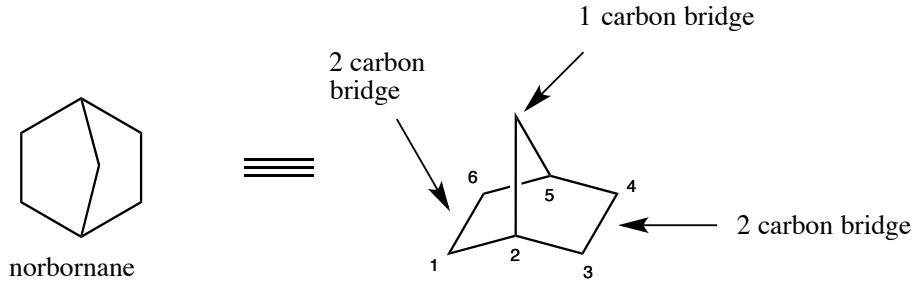

cis-Decalin:

norbornane
C_7H_{12}
Degrees of unsaturation: 2

2 bridge head carbons (2 and 5)
6 membered ring in a boat conformation

You are **not** responsible for nomenclature of bridged bicyclic compounds described below, but you should know norbornane and decalin structures above

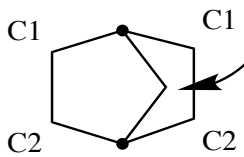

Bicyclic Nomenclature: **2, 2, 1**

bridge head is in between 1 carbon

there are two sets of two carbons (C1, C2) on both sides of the bridge head, hence, 2, 2

Bicyclic Nomenclature: **4, 4, 0**

bridge heads in position 0

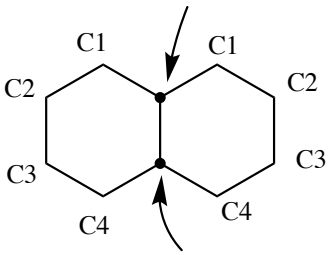

bridge heads in position 0

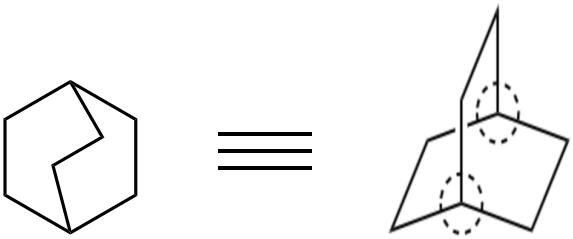

<u>A tricyclic compound:</u>

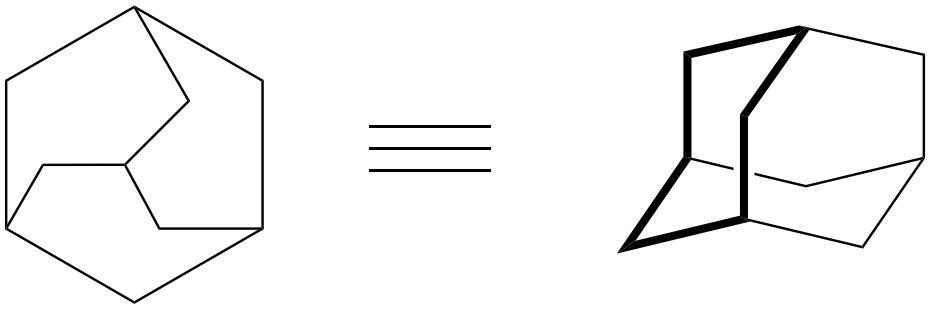

Adamantane

- This will be the basic structure of diamond

Diamond:

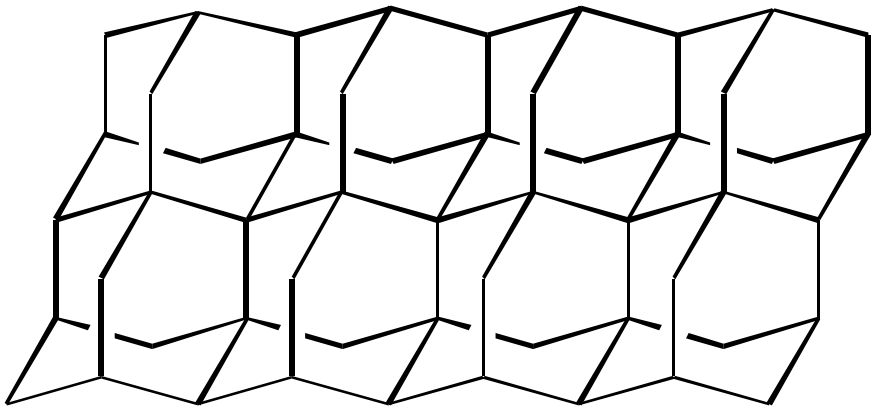

Steroids:

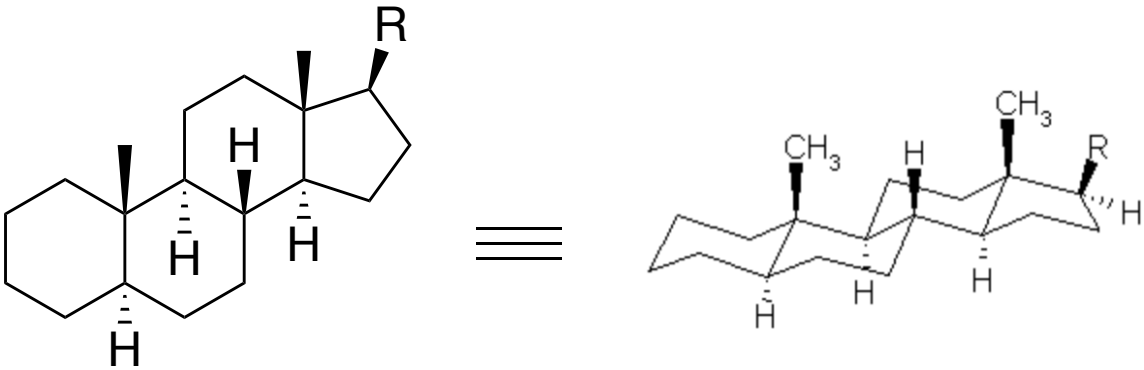